Telling time - 1 minute intervals

Grade 2 Time Worksheet

Write the time below each clock.

1.

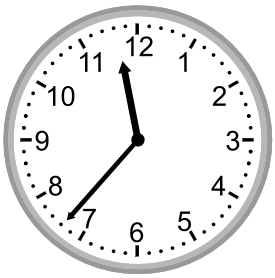

11:37

2.

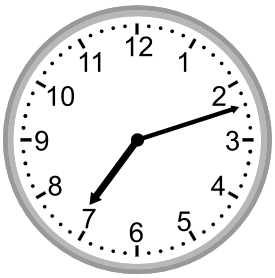

7:12

3.

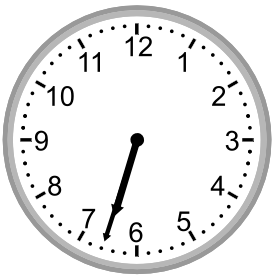

6:33

4.

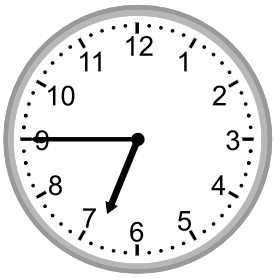

6:45

5.

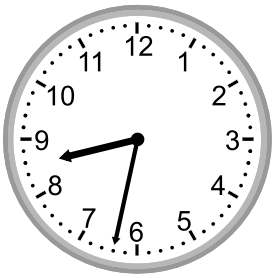

8:32

6.

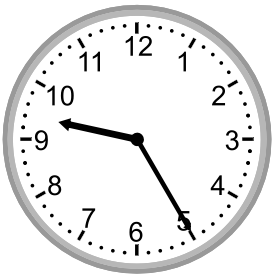

9:25

7.

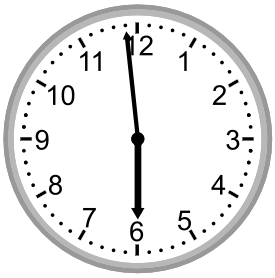

5:59

8.

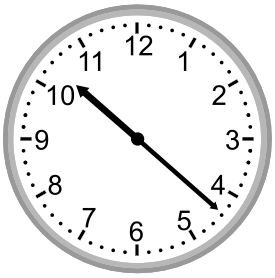

10:22

9.

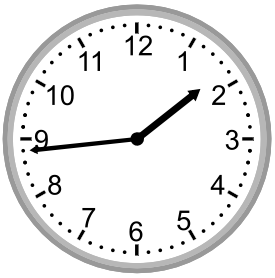

1:44

© www.k5learning.com